Name _____ Date _____

Color the larger part and complete the number bond. Write the number sentence starting with the larger part.

1. 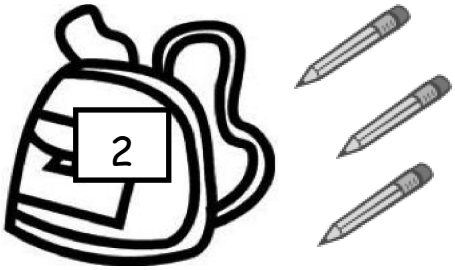

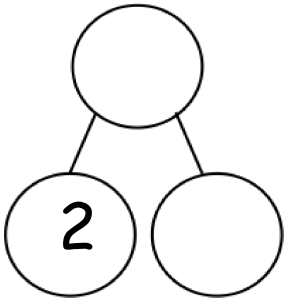

□ + □ = □

2.

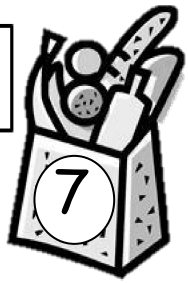

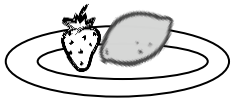

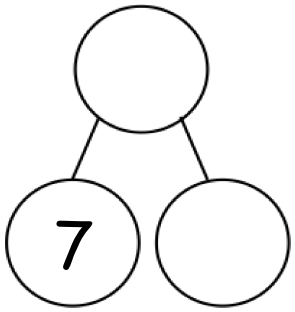

□ = □ + □

3. 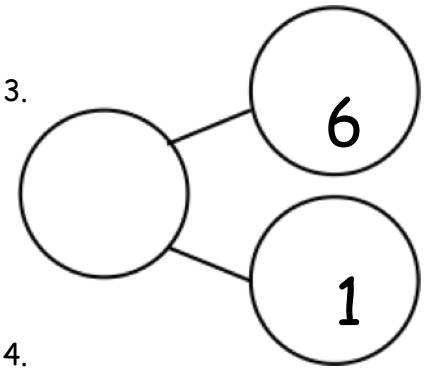

_____ + _____ = _____

4. 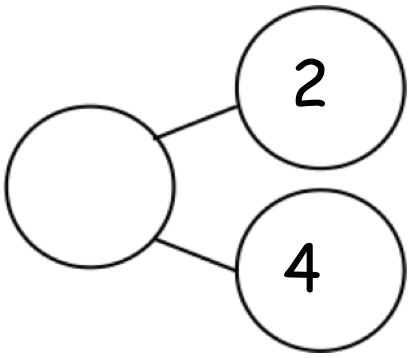

_____ = _____ + _____

© 2012 Common Core, Inc. All rights reserved. commoncore.org

5.

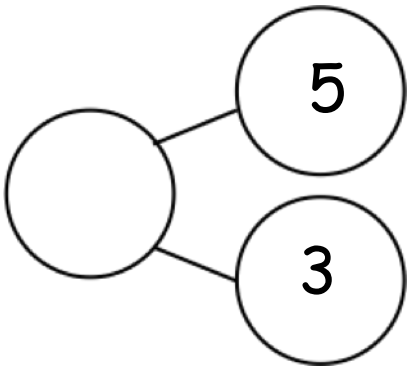

_____ = _____ + _____

6.

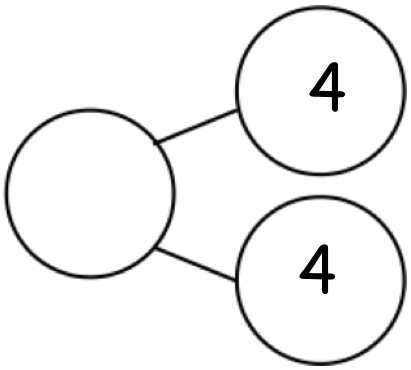

_____ + _____ = _____

7.

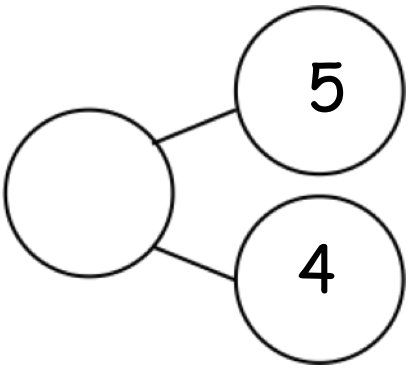

_____ = _____ + _____

© 2012 Common Core, Inc. All rights reserved. commoncore.org