Name_____

Circle Constructions

Date_____ Period____

Locate the center of each circle.

1)

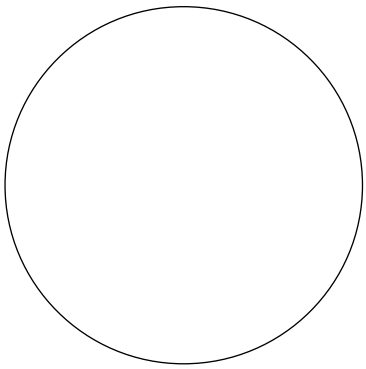

2)

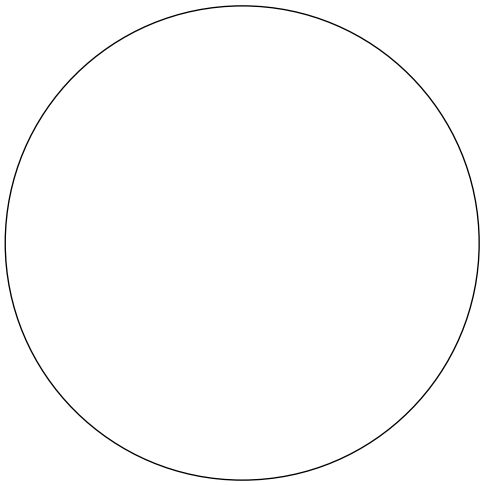

Construct a line segment tangent to the circle through the point given.

3)

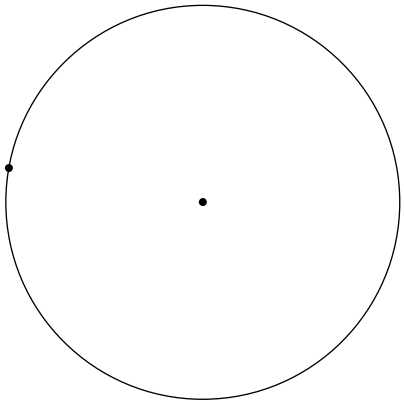

4)

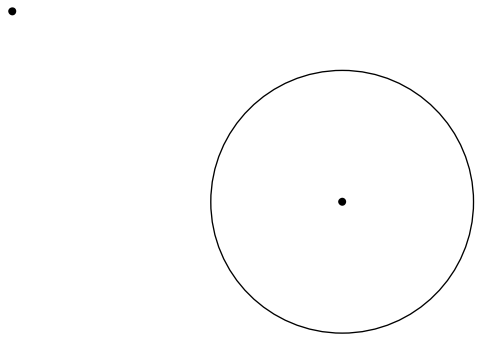

Circumscribe a circle about each rectangle.

5)

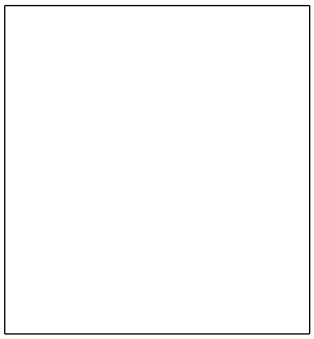

6)

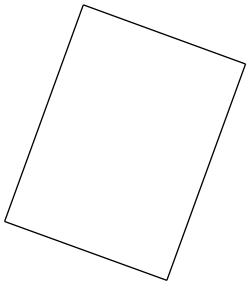

Construct a circle that passes through the points given.

7)

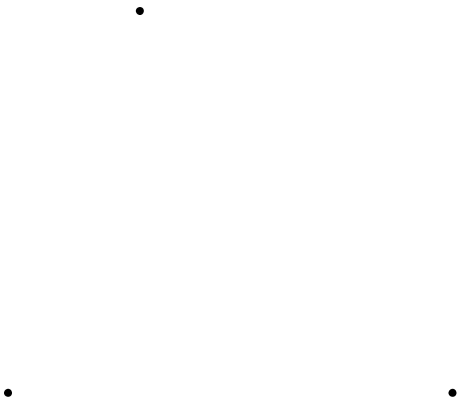

8)

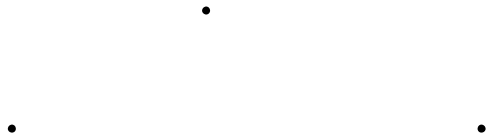

Circumscribe a circle about each triangle.

9)

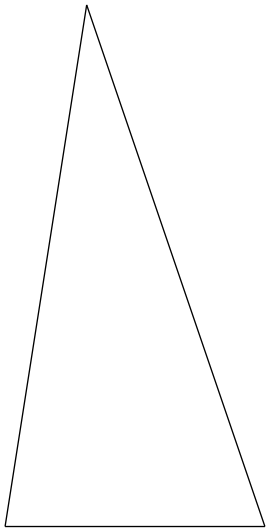

Inscribe a circle in each triangle.

10)

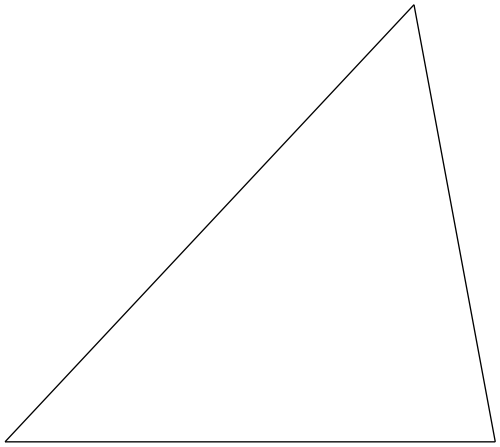